Uhrzeit Vor und nach dem Mittag auf die Viertelstunde genau

AB 4

3 Uhr + 12 Stunden = _____

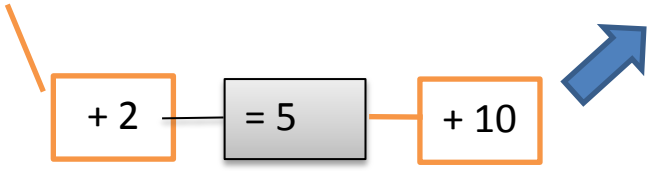

5 Uhr + 12 Stunden = _____

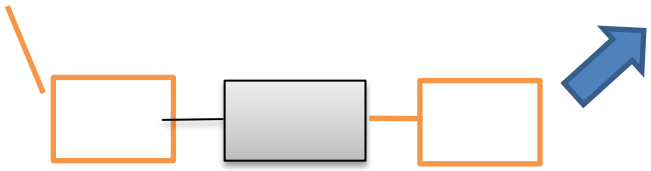

7 Uhr + 12 Stunden = _____

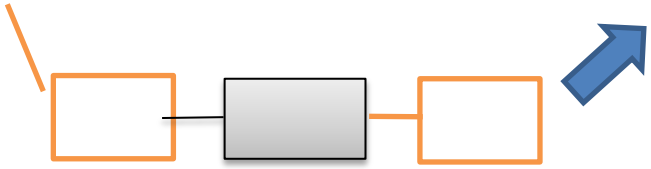

10 Uhr + 12 Stunden = _____

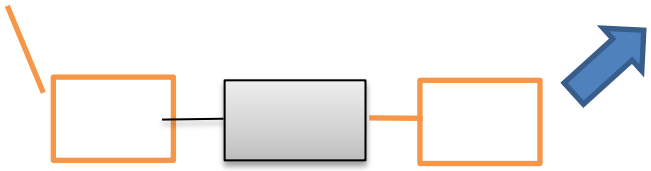

2 Uhr + 12 Stunden = _____

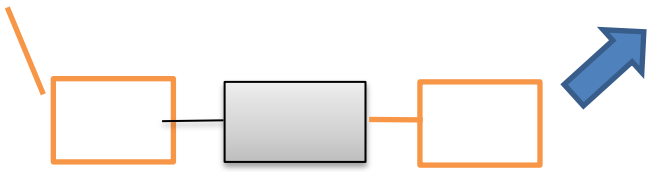

6 Uhr + 12 Stunden = _____

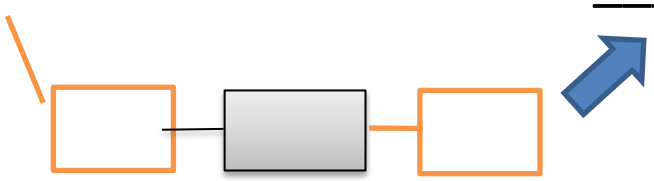

Uhrzeit ablesen - digital

auf die Viertelstunde genau

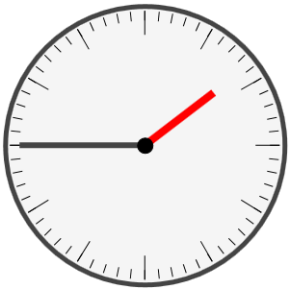

AB 5

am Morgen:

1:45 Uhr

am Nachmittag / Abend:

13:45 Uhr

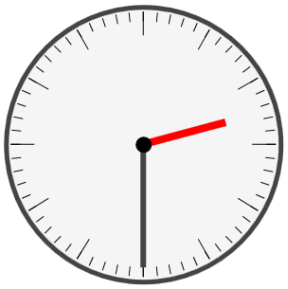

am Morgen:

am Nachmittag / Abend:

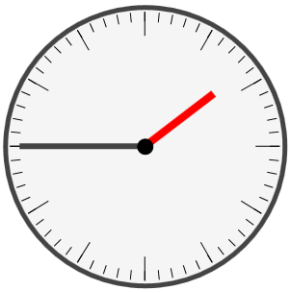

am Morgen:

am Nachmittag / Abend:

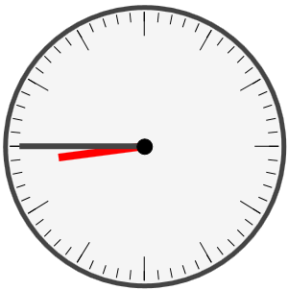

am Morgen:

am Nachmittag / Abend:

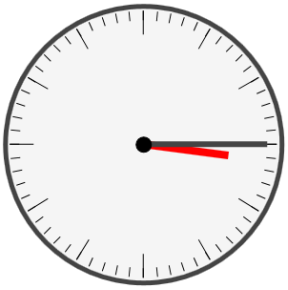

am Morgen:

am Nachmittag / Abend:

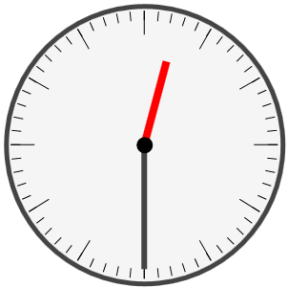

am Morgen:

am Nachmittag / Abend:

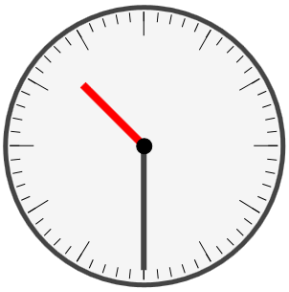

am Morgen:

am Nachmittag / Abend:

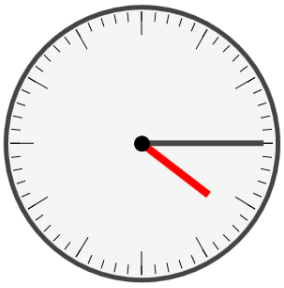

am Morgen:

am Nachmittag / Abend:

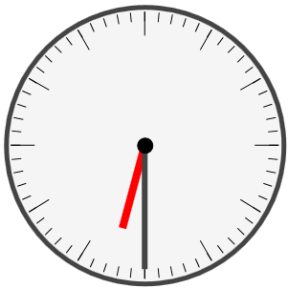

am Morgen:

am Nachmittag / Abend:

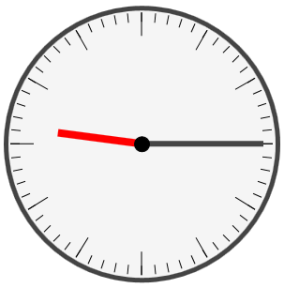

am Morgen:

am Nachmittag / Abend: