Ergänzen

10 1 + _____	**10** 9 + _____	**9** 1 + _____
9 8 + _____	**8** 1 + _____	**8** 7 + _____
7 1 + _____	**7** 6 + _____	**6** 1 + _____
6 5 + _____	**5** 1 + _____	**5** 4 + _____
4 1 + _____	**4** 3 + _____	**3** 1 + _____

Zahlenhäuser

7	
	6

9	
1	

10	
	1

8	
1	

6	
1	

5	
1	

9	
8	

10	
9	

8	
	7

6	
	5

4	
	1

7	
1	

Minusaufgaben

10 - 1 = ☐

7 - 6 = ☐

9 - 1 = ☐

10 - 9 = ☐

8 - ☐ = 1

5 - ☐ = 1

3 - ☐ = 2

9 - ☐ = 8

☐ - 3 = 1

☐ - 1 = 5

☐ - 7 = 1

☐ - 1 = 8

9 - 8 = ☐

☐ - 5 = 1

7 - 1 = ☐

6 - ☐ = 5